Times Tables 7

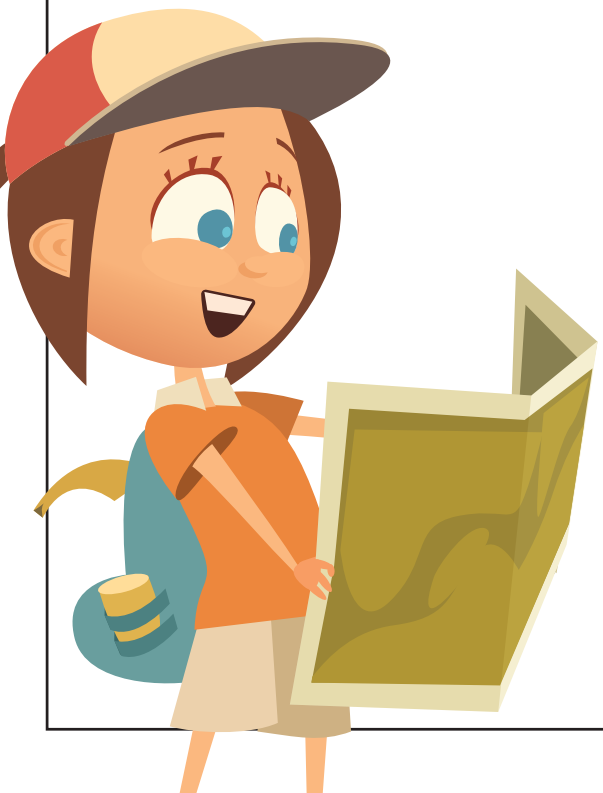

Help navigate the forest by solving the sums below.

8 × 7 =

5 × 7 =

7 × 7 =

6 × 7 =

4 × 7 =

3 × 7 =

11 × 7 =

12 × 7 =