3 Complete the table.

Shape	Polygon?	Number of sides	Number of right angles	Number of pairs of parallel sides	Number of equal sides
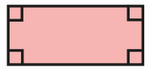	Yes	4	4	2	2 pairs
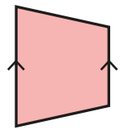					2
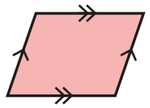					
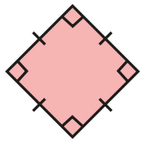					
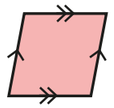					
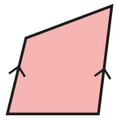					

What is the same about all of the shapes?

What is different?

4 Draw the shapes on the grid.

a) square **b)** trapezium **c)** parallelogram

5

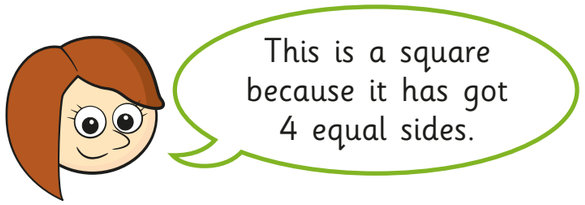

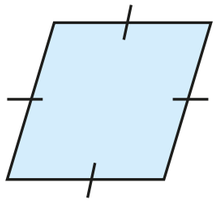

Do you agree with Rosie? _____

Explain your answer.

6 Complete this Frayer Model to describe a quadrilateral.

My definition	Key characteristics
Quadrilateral	
Example	Non-example

© White Rose Maths 2020